Year 1	Block 5	Unit: Addition and subtraction within 20

Key Vocabulary:

addition	subtraction	add	subtract	number bonds
more	less	difference	fewer	greater

What will I know by the end of this unit?

Find and make number bonds to 20:

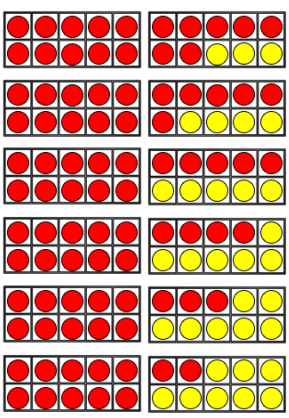

17 + 3 = 20

20	
17	3

16 + 4 = 20

20	
16	4

15 + 5 = 20

20	
15	5

14 + 6 = 20

20	
14	6

13 + 7 = 20

20	
13	7

12 + 8 = 20

20	
12	8

Doubles:

Double each number to complete the table.

Number	Double
1	2
2	4
3	6
4	8
5	10
6	12
7	14
8	16
9	18
10	20

Near doubles:

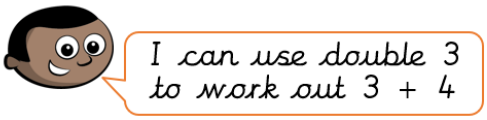

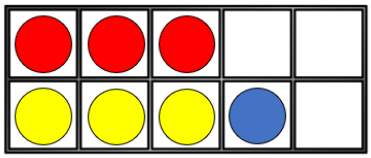

3 + 4 = 7

3 + 4 is equal to double 3 plus 1

Subtraction one using number bonds:

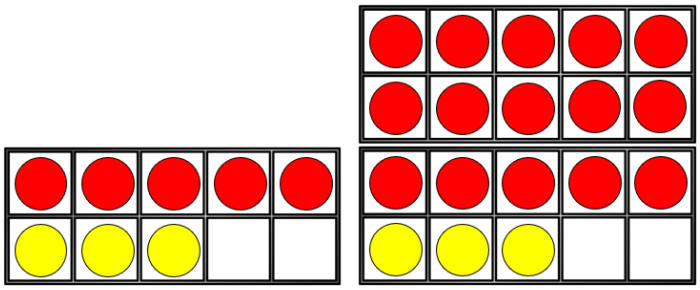

8 – 3 = 5

18 – 3 = 15

Subtraction – finding the difference:

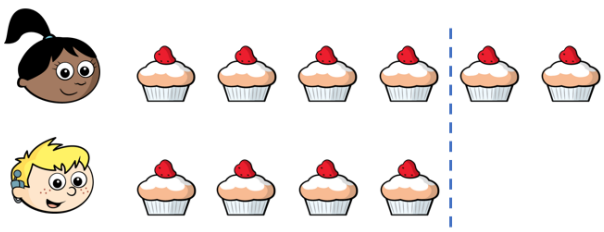

How many more cakes does Sam have than Max?

Sam has 2 more cakes than Max.

Missing number problems:

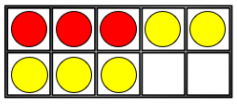

First there were 3 frogs in the pond.
Then some more frogs jumped into the pond.

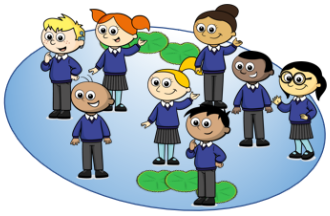

Now there are 8 frogs in the pond.

How many frogs jumped in the pond?

5